Name : _____ Score : _____

Surface Area - Rectangular Prism

□ = 1 cm^2

Find the surface area of each rectangular prism.

1)

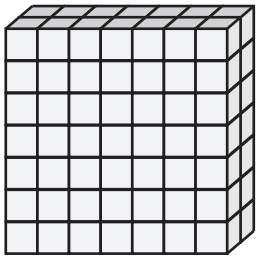

Surface Area = _____

2)

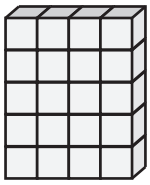

Surface Area = _____

3)

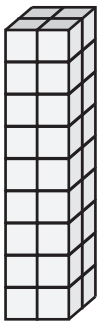

Surface Area = _____

4)

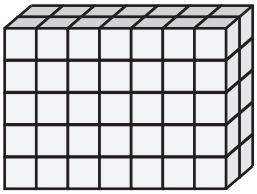

Surface Area = _____

5)

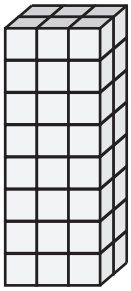

Surface Area = _____

6)

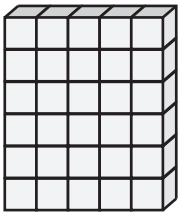

Surface Area = _____

7)

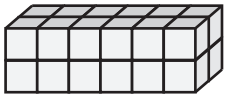

Surface Area = _____

8)

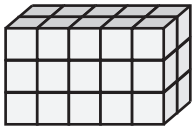

Surface Area = _____

9)

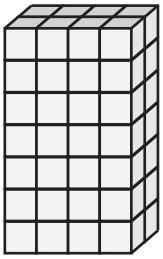

Surface Area = _____

Name : _____ Score : _____

Answer Key

□ = 1 cm^2

Find the surface area of each rectangular prism.

1)

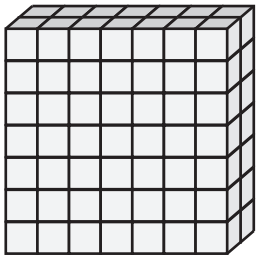

Surface Area = **154 cm^2**

2)

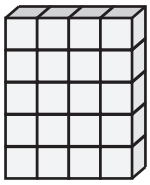

Surface Area = **58 cm^2**

3)

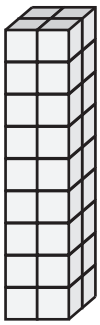

Surface Area = **80 cm^2**

4)

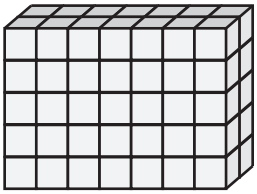

Surface Area = **118 cm^2**

5)

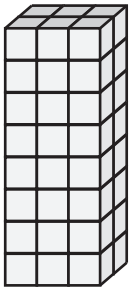

Surface Area = **92 cm^2**

6)

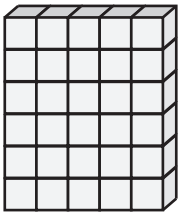

Surface Area = **82 cm^2**

7)

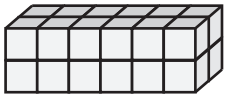

Surface Area = **56 cm^2**

8)

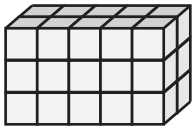

Surface Area = **62 cm^2**

9)

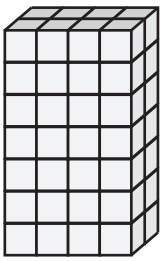

Surface Area = **100 cm^2**